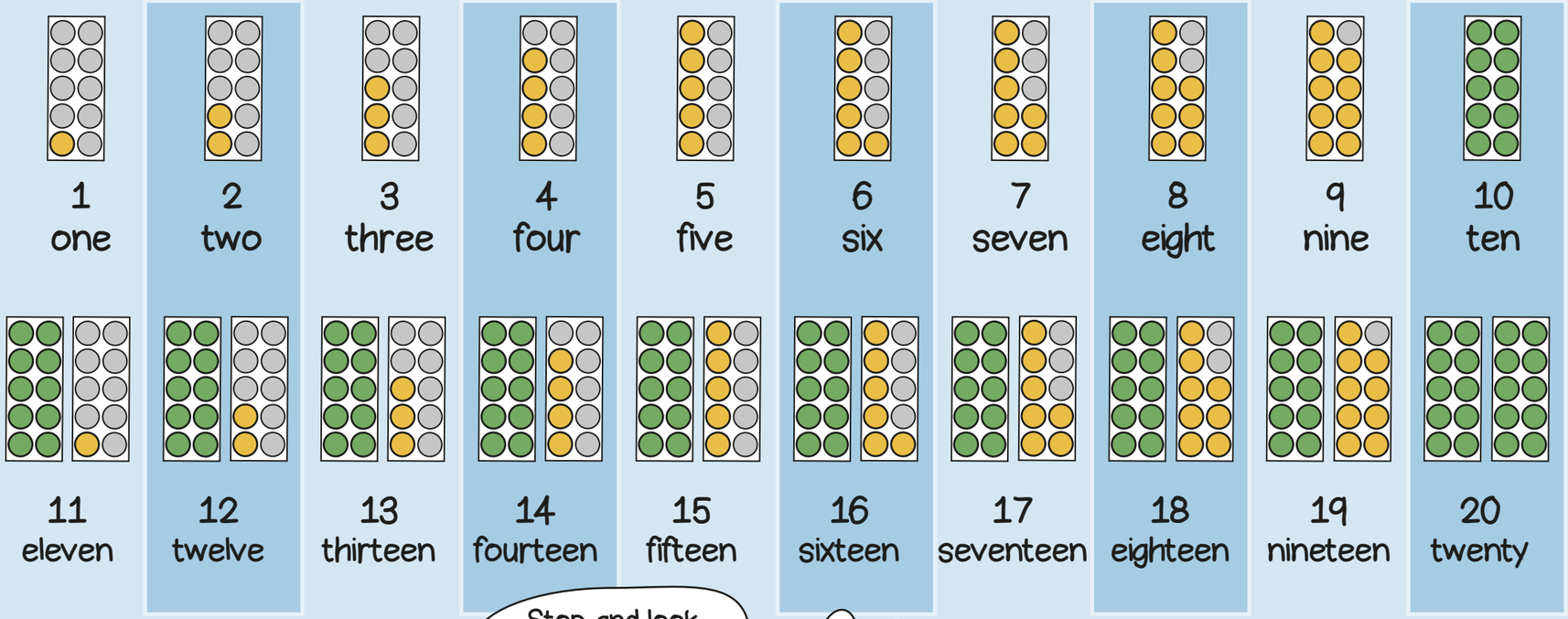

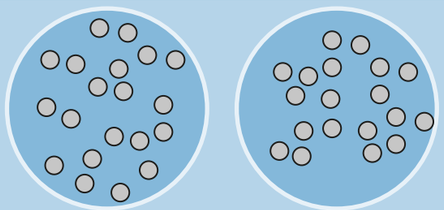

20 is more than 19
19 is less than 20

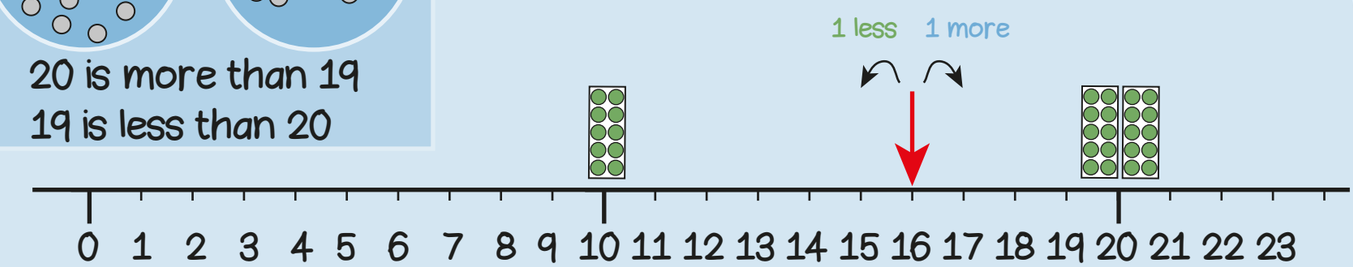

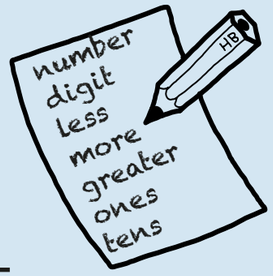

Stop and look.
What do you notice?

1 less than 16 is 15 1 more than 16 is 17

5 = 5 + 0	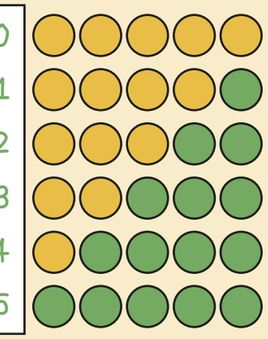	5 − 0 = 5
5 = 4 + 1		5 − 1 = 4
5 = 3 + 2		5 − 2 = 3
5 = 2 + 3		5 − 3 = 2
5 = 1 + 4		5 − 4 = 1
5 = 0 + 5		5 − 5 = 0

6 = 6 + 0	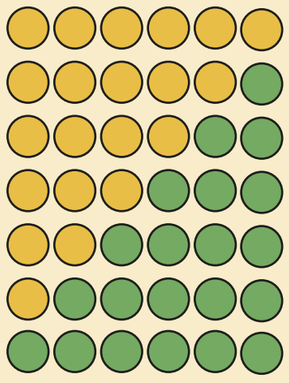	6 − 0 = 6
6 = 5 + 1		6 − 1 = 5
6 = 4 + 2		6 − 2 = 4
6 = 3 + 3		6 − 3 = 3
6 = 2 + 4		6 − 4 = 2
6 = 1 + 5		6 − 5 = 1
6 = 0 + 6		6 − 6 = 0

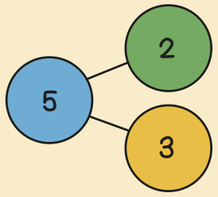

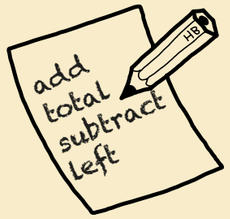

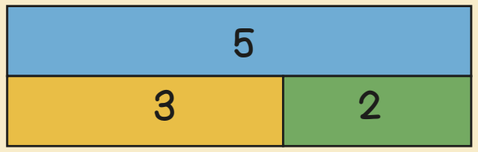

5 is the whole
2 is a part
3 is a part

Year 1 Term 1

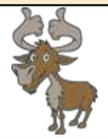

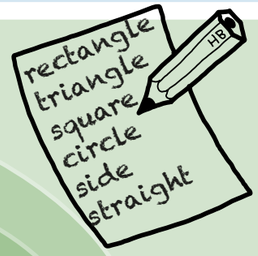

Rectangles are 2D shapes with 4 straight sides and 4 right angles

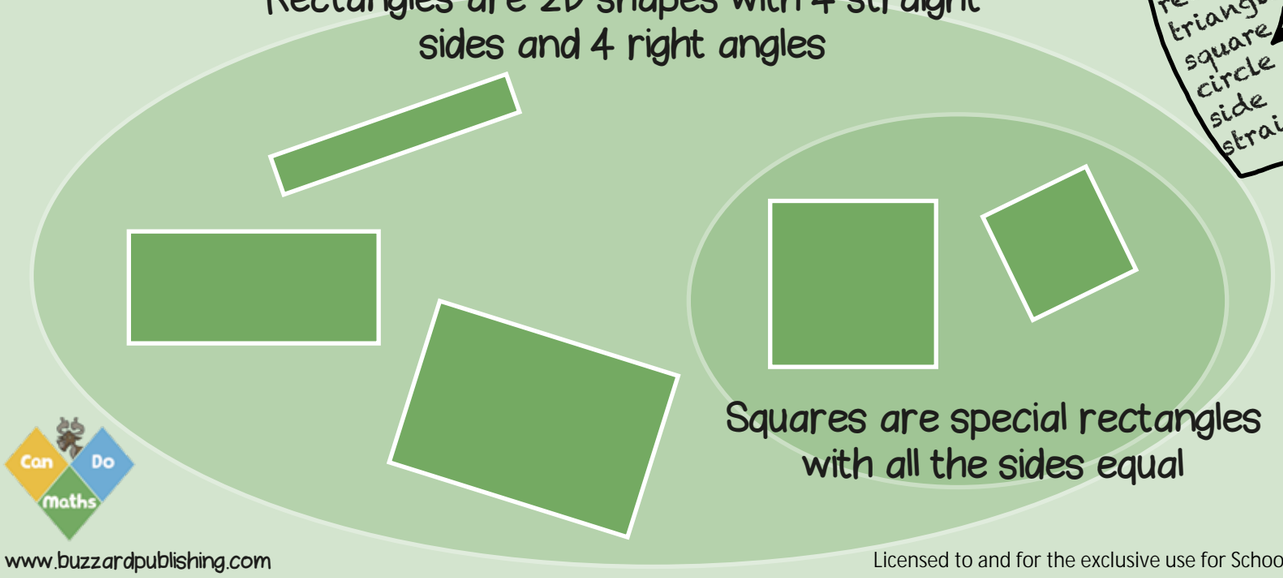

Squares are special rectangles with all the sides equal

Triangles are 2D shapes with 3 straight sides

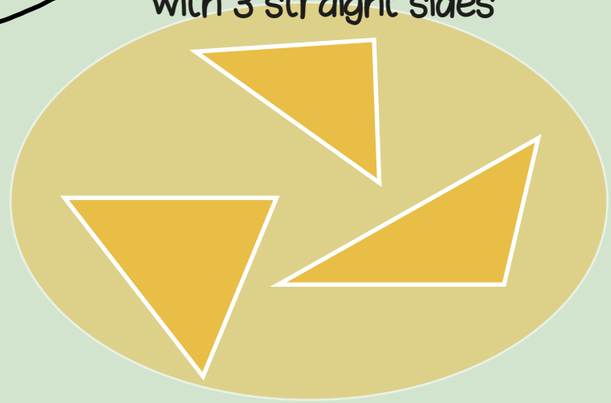

Circles are 2D shapes where the distance from the centre to the edge is always the same

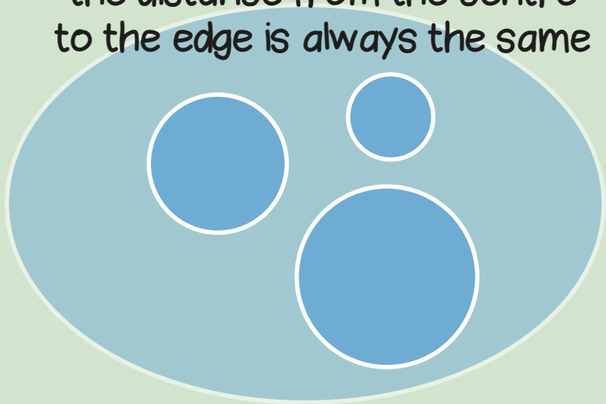

Licensed to and for the exclusive use for School organisation_Naunton Park Primary School

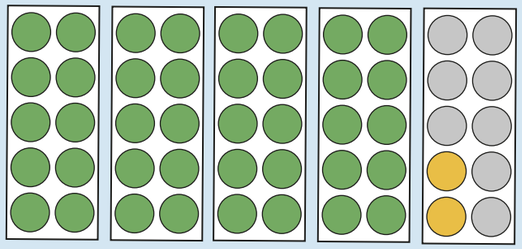

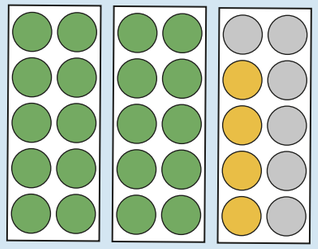

42
forty-two
4 tens and 2 ones

24
twenty-four
2 tens and 4 ones

1	2	3	4	5	6	7	8	9	10
11	12	13	14	15	16	17	18	19	20
21	22	23	24	25	26	27	28	29	30
31	32	33	34	35	36	37	38	39	40
41	42	43	44	45	46	47	48	49	50
51	52	53	54	55	56	57	58	59	60
61	62	63	64	65	66	67	68	69	70
71	72	73	74	75	76	77	78	79	80
81	82	83	84	85	86	87	88	89	90
91	92	93	94	95	96	97	98	99	100

42 is more than 24 so
24 is less than 42

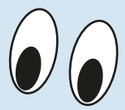

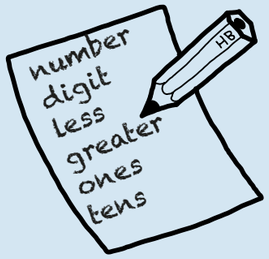

Stop and look.
What do you notice?

1 less than 17 is 16 (1 less) — 1 more than 17 is 18 (1 more)

1 less than 57 is 56 (1 less) — 1 more than 57 is 58 (1 more)

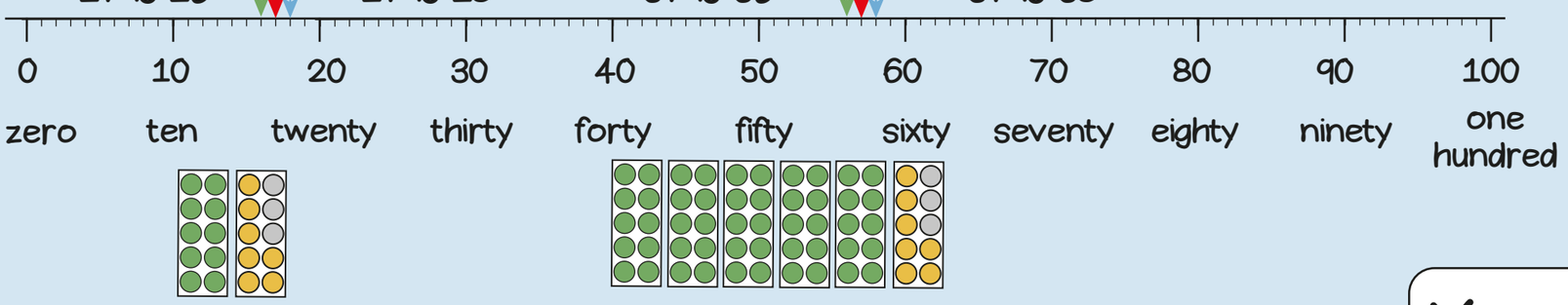

7 = 7 + 0	7 − 0 = 7
7 = 6 + 1	7 − 1 = 6
7 = 5 + 2	7 − 2 = 5
7 = 4 + 3	7 − 3 = 4
7 = 3 + 4	7 − 4 = 3
7 = 2 + 5	7 − 5 = 2
7 = 1 + 6	7 − 6 = 1
7 = 0 + 7	7 − 7 = 0

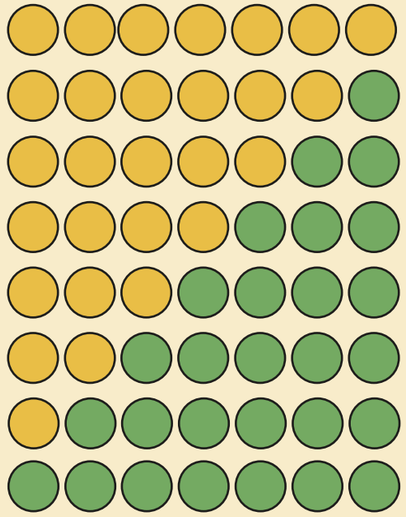

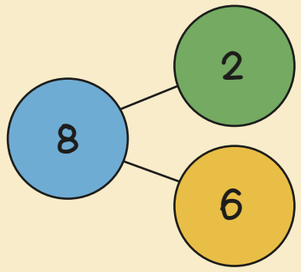

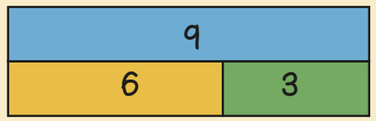

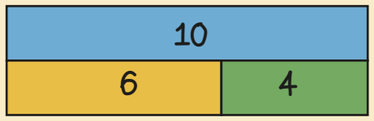

8 is the whole
2 is a part
6 is a part

Year 1 Term 2

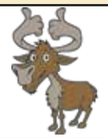

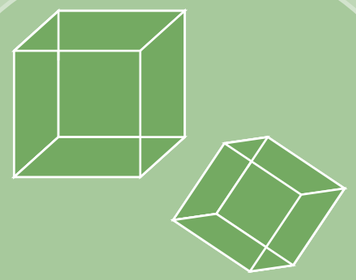

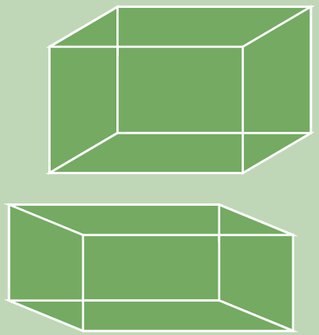

Cuboids are 3D shapes with
6 rectangle faces

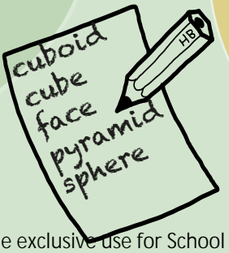

Cubes are special cuboids
with 6 square faces

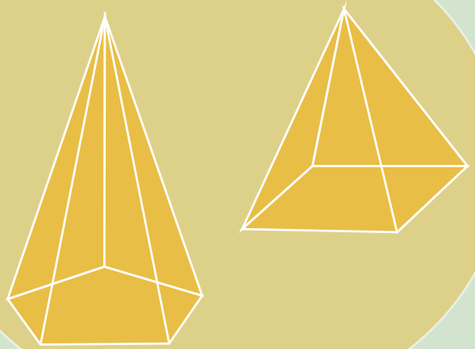

Pyramids have a base and
triangle faces.

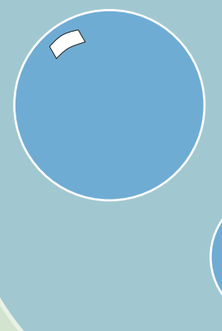

Spheres are 3D shapes
like balls

Licensed to and for the exclusive use for School organisation_Naunton Park Primary School

11 = 11 + 0
11 = 10 + 1
11 = 9 + 2
11 = 8 + 3
11 = 7 + 4
11 = 6 + 5
11 = 5 + 6
11 = 4 + 7
11 = 3 + 8
11 = 2 + 9
11 = 1 + 10
11 = 0 + 11

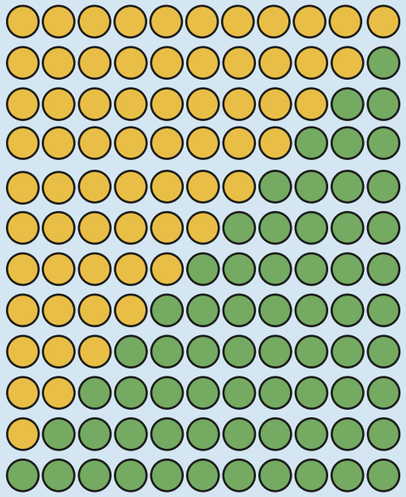

11 − 0 = 11
11 − 1 = 10
11 − 2 = 9
11 − 3 = 8
11 − 4 = 7
11 − 5 = 6
11 − 6 = 5
11 − 7 = 4
11 − 8 = 3
11 − 9 = 2
11 − 10 = 1
11 − 11 = 0

12 = 12 + 0
12 = 11 + 1
12 = 10 + 2
12 = 9 + 3
12 = 8 + 4
12 = 7 + 5
12 = 6 + 6
12 = 5 + 7
12 = 4 + 8
12 = 3 + 9
12 = 2 + 10
12 = 1 + 11
12 = 0 + 12

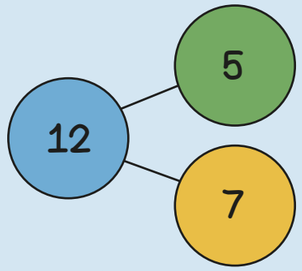

5 is one part
7 is one part
12 is the whole

12 − 0 = 12
12 − 1 = 11
12 − 2 = 10
12 − 3 = 9
12 − 4 = 8
12 − 5 = 7
12 − 6 = 6
12 − 7 = 5
12 − 8 = 4
12 − 9 = 3
12 − 10 = 2
12 − 11 = 1
12 − 12 = 0

13 = 13 + 0
13 = 12 + 1
13 = 11 + 2
13 = 10 + 3
13 = 9 + 4
13 = 8 + 5
13 = 7 + 6
13 = 6 + 7
13 = 5 + 8
13 = 4 + 9
13 = 3 + 10
13 = 2 + 11
13 = 1 + 12
13 = 0 + 13

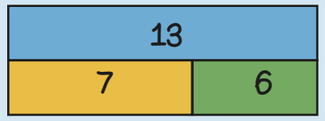

7 is one part
6 is one part
13 is the whole

13 − 0 = 13
13 − 1 = 12
13 − 2 = 11
13 − 3 = 10
13 − 4 = 9
13 − 5 = 8
13 − 6 = 7
13 − 7 = 6
13 − 8 = 5
13 − 9 = 4
13 − 10 = 3
13 − 11 = 2
13 − 12 = 1
13 − 13 = 0

16 = 16 + 0
16 = 15 + 1
16 = 14 + 2
16 = 13 + 3
16 = 12 + 4
16 = 11 + 5
16 = 10 + 6
16 = 9 + 7
16 = 8 + 8
16 = 7 + 9
16 = 6 + 10
16 = 5 + 11
16 = 4 + 12
16 = 3 + 13
16 = 2 + 14
16 = 1 + 15
16 = 0 + 16

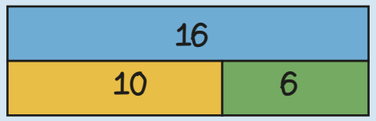

10 is one part
6 is one part
16 is the whole

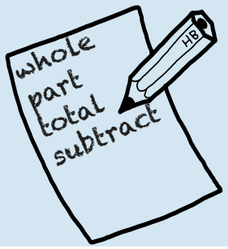

16 − 0 = 16
16 − 1 = 15
16 − 2 = 14
16 − 3 = 13
16 − 4 = 12
16 − 5 = 11
16 − 6 = 10
16 − 7 = 9
16 − 8 = 8
16 − 9 = 7
16 − 10 = 6
16 − 11 = 5
16 − 12 = 4
16 − 13 = 2
16 − 14 = 2
16 − 15 = 1
16 − 16 = 0

15 = 15 + 0
15 = 14 + 1
15 = 13 + 2
15 = 12 + 3
15 = 11 + 4
15 = 10 + 5
15 = 9 + 6
15 = 8 + 7
15 = 7 + 8
15 = 6 + 9
15 = 5 + 10
15 = 4 + 11
15 = 3 + 12
15 = 2 + 13
15 = 1 + 14
15 = 0 + 15

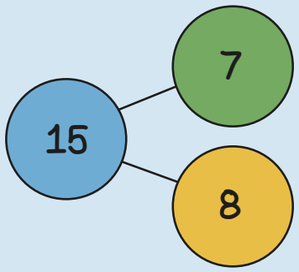

7 is one part
8 is one part
15 is the whole

15 − 0 = 15
15 − 1 = 14
15 − 2 = 13
15 − 3 = 12
15 − 4 = 11
15 − 5 = 10
15 − 6 = 9
15 − 7 = 8
15 − 8 = 7
15 − 9 = 6
15 − 10 = 5
15 − 11 = 4
15 − 12 = 3
15 − 13 = 2
15 − 14 = 1
15 − 15 = 0

14 = 14 + 0
14 = 13 + 1
14 = 12 + 2
14 = 11 + 3
14 = 10 + 4
14 = 9 + 5
14 = 8 + 6
14 = 7 + 7
14 = 6 + 8
14 = 5 + 9
14 = 4 + 10
14 = 3 + 11
14 = 2 + 12
14 = 1 + 13
14 = 0 + 14

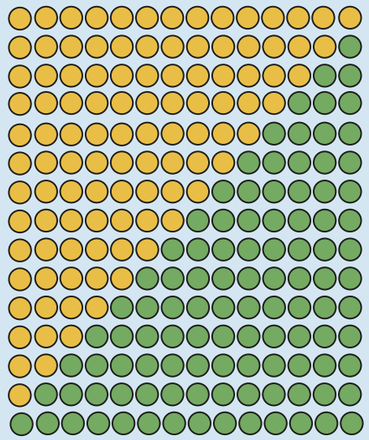

14 − 0 = 14
14 − 1 = 13
14 − 2 = 12
14 − 3 = 11
14 − 4 = 10
14 − 5 = 9
14 − 6 = 8
14 − 7 = 7
14 − 8 = 6
14 − 9 = 5
14 − 10 = 4
14 − 11 = 3
14 − 12 = 2
14 − 13 = 1
14 − 14 = 0

Year 1 Term 3

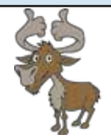

Tree A is taller than tree B
so tree B is shorter than tree A.

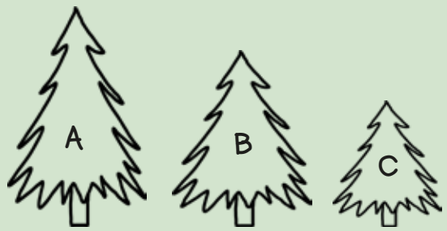

Tree C is the shortest.

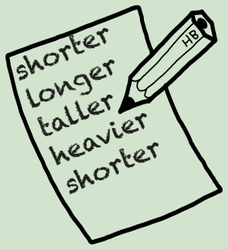

The yellow line is longer than the green line
so the green line is shorter than the yellow line.

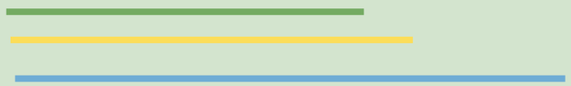

The blue line is longest.

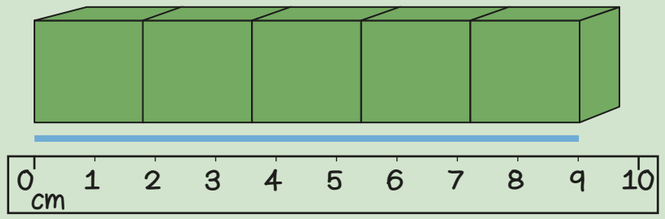

The blue line is 5 blocks long.

The blue line is 9 centimetres long.

Licensed to and for the exclusive use for School organisation_Naunton Park Primary School

17 = 17 + 0
17 = 16 + 1
17 = 15 + 2
17 = 14 + 3

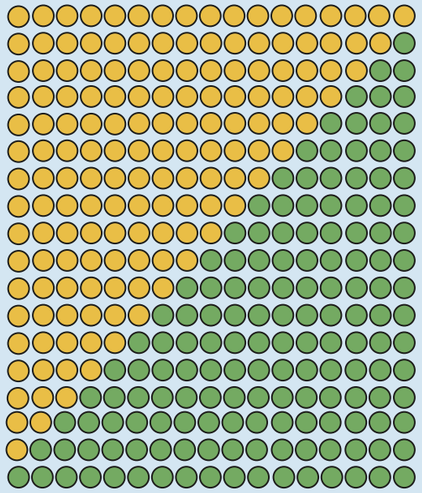

17 = 13 + 4
17 = 12 + 5
17 = 11 + 6
17 = 10 + 7
17 = 9 + 8
17 = 8 + 9
17 = 7 + 10
17 = 6 + 11
17 = 5 + 12
17 = 4 + 13
17 = 3 + 14
17 = 2 + 15
17 = 1 + 16
17 = 0 + 17

17 − 0 = 17
17 − 1 = 16
17 − 2 = 15
17 − 3 = 14
17 − 4 = 13
17 − 5 = 12
17 − 6 = 11
17 − 7 = 10
17 − 8 = 9
17 − 9 = 8
17 − 10 = 7
17 − 11 = 6
17 − 12 = 5
17 − 13 = 4
17 − 14 = 3
17 − 15 = 2
17 − 16 = 1
17 − 17 = 0

18 = 18 + 0
18 = 17 + 1
18 = 16 + 2
18 = 15 + 3
18 = 14 + 4

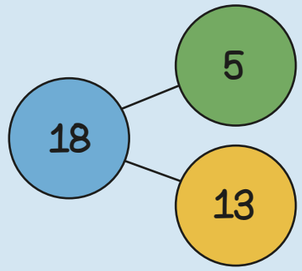

18 = 13 + 5
18 = 12 + 6
18 = 11 + 7
18 = 10 + 8
18 = 9 + 9
18 = 8 + 10
18 = 7 + 11
18 = 6 + 12
18 = 5 + 13
18 = 4 + 14
18 = 3 + 15
18 = 2 + 16
18 = 1 + 17
18 = 0 + 18

5 is one part
13 is one part
18 is the whole

18 − 0 = 18
18 − 1 = 17
18 − 2 = 16
18 − 3 = 15
18 − 4 = 14
18 − 5 = 13
18 − 6 = 12
18 − 7 = 11
18 − 8 = 10
18 − 9 = 9
18 − 10 = 8
18 − 11 = 7
18 − 12 = 6
18 − 13 = 5
18 − 14 = 4
18 − 15 = 3
18 − 16 = 2
18 − 17 = 1
18 − 18 = 0

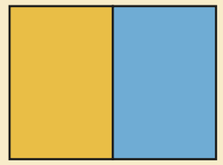

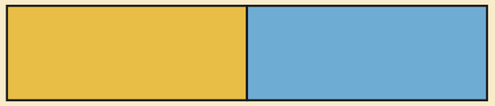

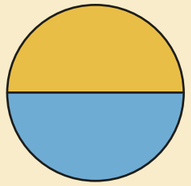

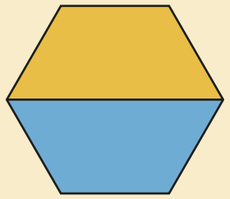

One half is one of two equal parts

$\frac{1}{2}$ of each shape is yellow.

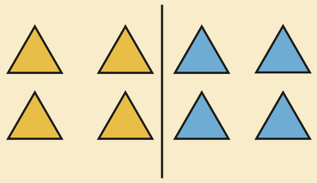

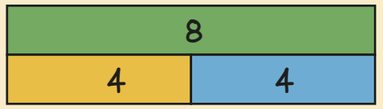

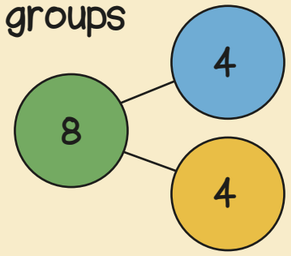

Share equally into 2 groups

19 = 19 + 0
19 = 18 + 1
19 = 17 + 2
19 = 16 + 3
19 = 15 + 4
19 = 14 + 5
19 = 13 + 6
19 = 12 + 7
19 = 11 + 8
19 = 10 + 9
19 = 9 + 10
19 = 8 + 11
19 = 7 + 12
19 = 6 + 13
19 = 5 + 14
19 = 4 + 15
19 = 3 + 16
19 = 2 + 17
19 = 1 + 18
19 = 0 + 19

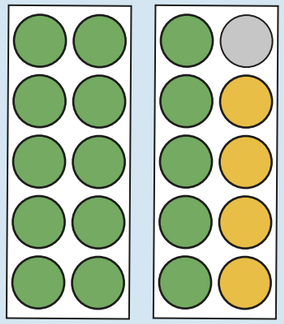

If I know
5 + 4 = 9
then I also know
15 + 4 = 19

19 − 0 = 19
19 − 1 = 18
19 − 2 = 17
19 − 3 = 16
19 − 4 = 15
19 − 5 = 14
19 − 6 = 13
19 − 7 = 12
19 − 8 = 11
19 − 9 = 10
19 − 10 = 9
19 − 11 = 8
19 − 12 = 7
19 − 13 = 6
19 − 14 = 5
19 − 15 = 4
19 − 16 = 3
19 − 17 = 2
19 − 18 = 1
19 − 19 = 0

20 = 20 + 0
20 = 19 + 1
20 = 18 + 2
20 = 17 + 3
20 = 16 + 4
20 = 15 + 5
20 = 14 + 6
20 = 13 + 7
20 = 12 + 8
20 = 11 + 9
20 = 10 + 10
20 = 9 + 11
20 = 8 + 12
20 = 7 + 13
20 = 6 + 14
20 = 5 + 15
20 = 4 + 16
20 = 3 + 17
20 = 2 + 18
20 = 1 + 19
20 = 0 + 20

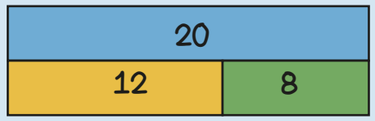

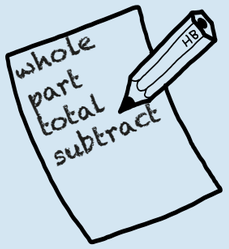

12 is one part
8 is one part
20 is the whole

20 − 0 = 20
20 − 1 = 19
20 − 2 = 18
20 − 3 = 17
20 − 4 = 16
20 − 5 = 15
20 − 6 = 14
20 − 7 = 13
20 − 8 = 12
20 − 9 = 11
20 − 10 = 10
20 − 11 = 9
20 − 12 = 8
20 − 13 = 7
20 − 14 = 6
20 − 15 = 5
20 − 16 = 4
20 − 17 = 3
20 − 18 = 2
20 − 19 = 1
20 − 20 = 0

One quarter is one of four equal parts

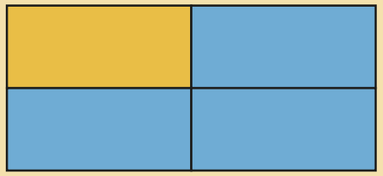

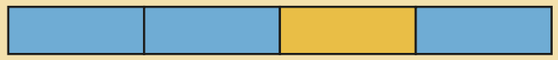

$\frac{1}{4}$ of each shape is yellow.

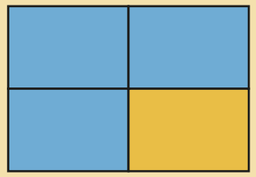

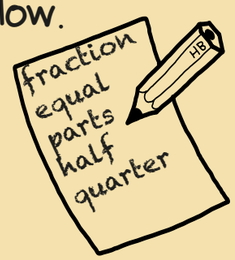

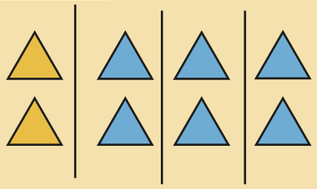

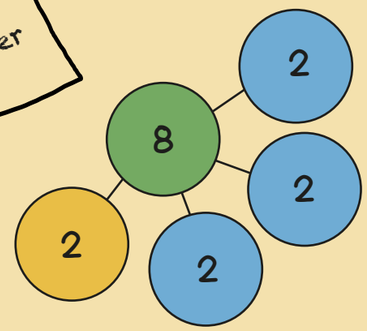

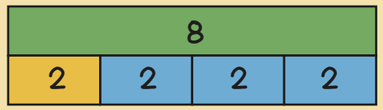

Share into 4 equal groups

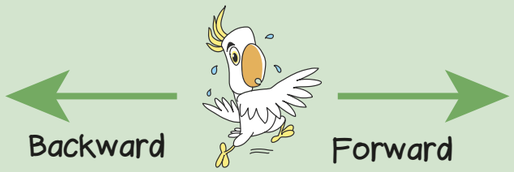

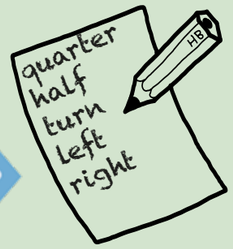

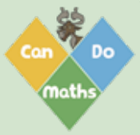

www.buzzardpublishing.com

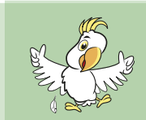

Coco is above Colin

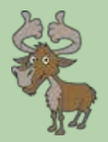

Colin is below Coco

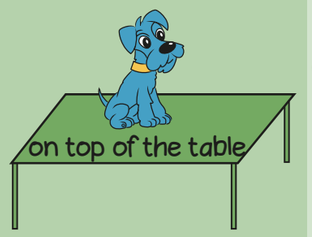

KeePuppI is between Colin and Coco

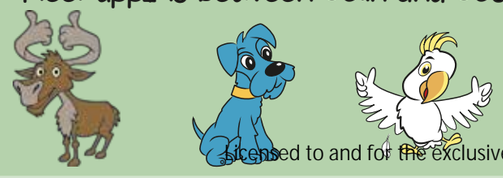

Year 1 Term 4

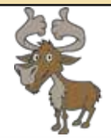

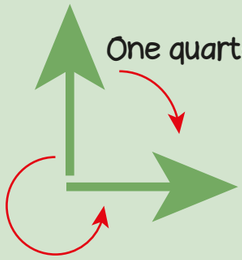

One quarter turn right

Three-quarter turn left

Licensed to and for the exclusive use for School organisation_Naunton Park Primary School

www.candomathsclub.co.uk

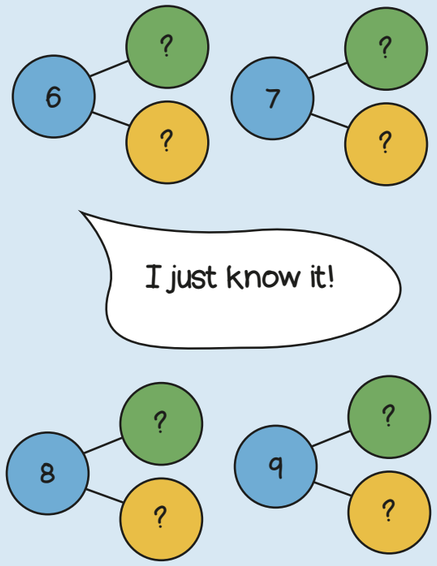

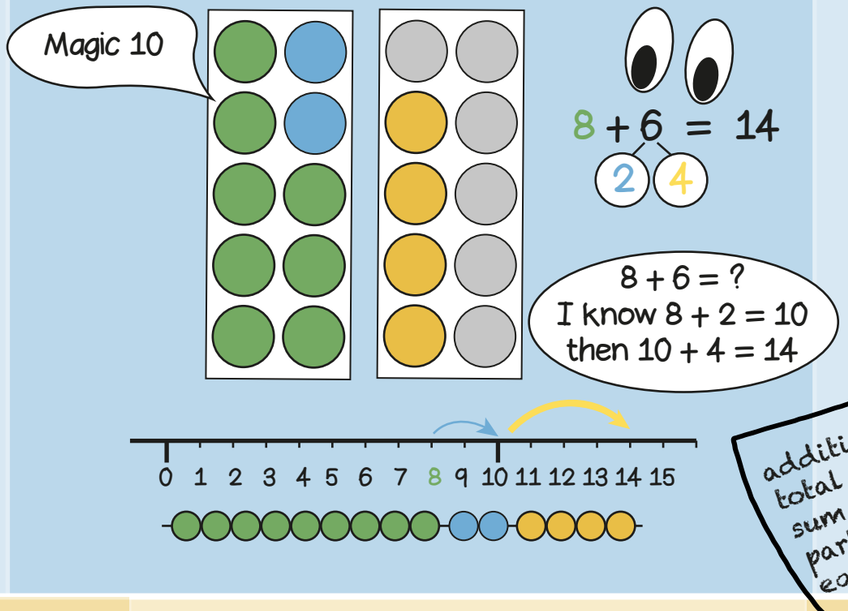

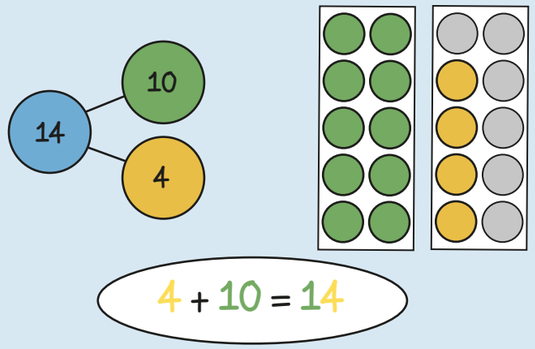

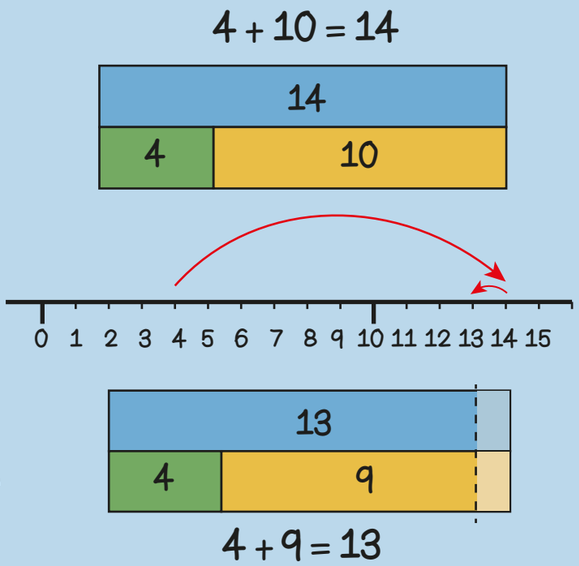

addition
total
sum

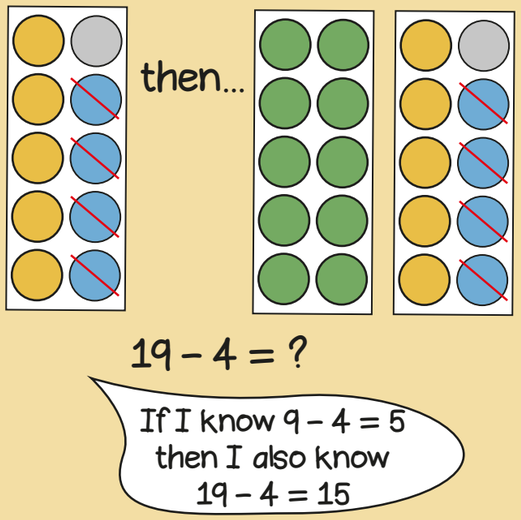

part whole

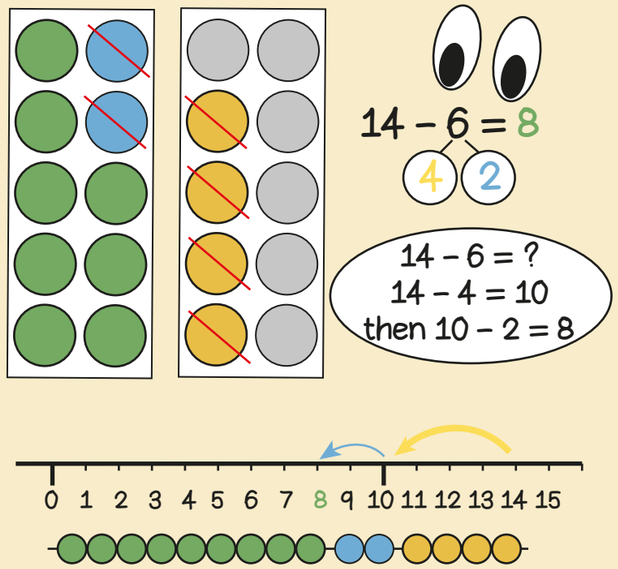

equals

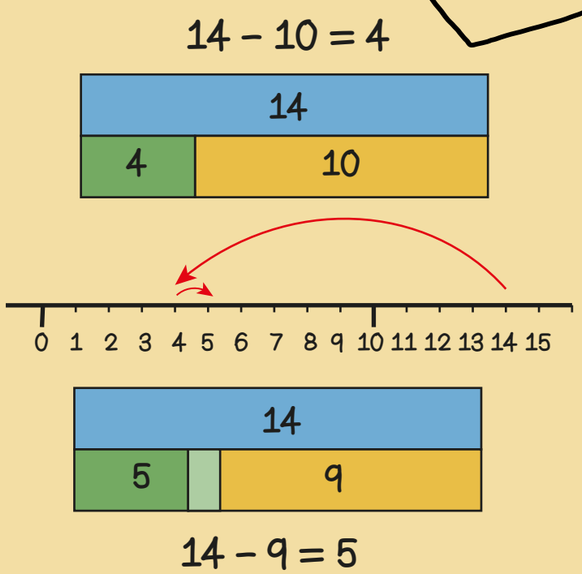

subtract

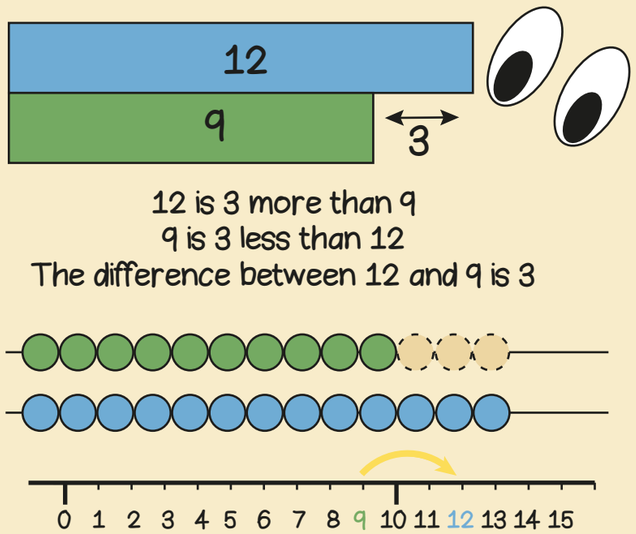

take away
difference

Year 1 Term 5

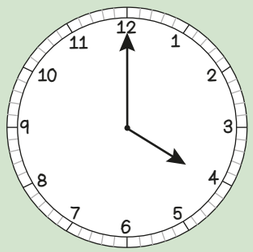

4 o'clock

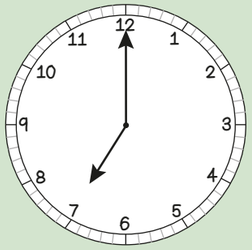

7 o'clock

o'clock
half past
tomorrow
yesterday

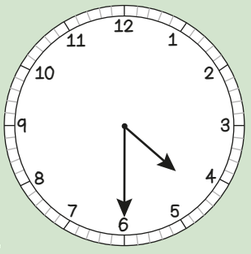

Half past 4

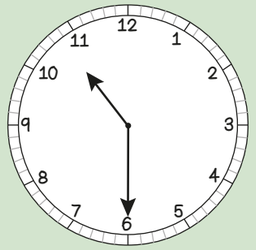

Half past 10

Monday Tuesday Wednesday Thursday Friday Saturday Sunday

May						
M	T	W	T	F	S	S
	1	2	3	4	5	6
7	8	9	10	11	12	13
14	15	16	17	18	19	20
21	22	23	24	25	26	27
28	29	30	31			

Today is Wednesday 16th May

Tomorrow is Thursday 17th May

Yesterday was Tuesday 15th May

January February March April May June July August September October November December

www.buzzardpublishing.com
Licensed to and for the exclusive use for School organisation_Naunton Park Primary School
www.candomathsclub.co.uk

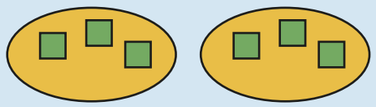

Double 3 is 6
3 + 3 = 6
2 groups of 3 = 6

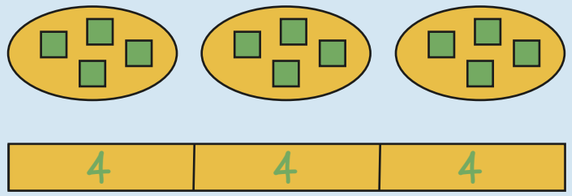

3 groups of 4

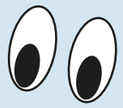

Three groups of 4
4 + 4 + 4 = 12

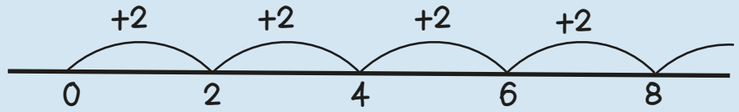

0, 2, 4, 6, 8, 10, 12, 14, 16, 18, 20 ...

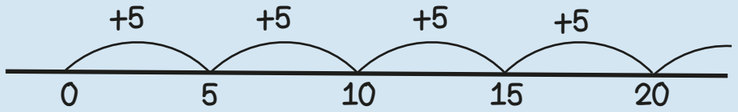

0, 5, 10, 15, 20, 25, 30, 35, 40, 45, 50 ...

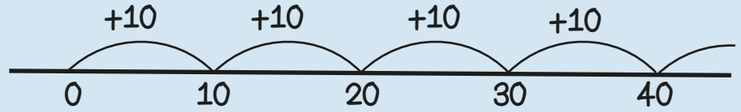

0, 10, 20, 30, 40, 50, 60, 70, 80, 90, 100 ...

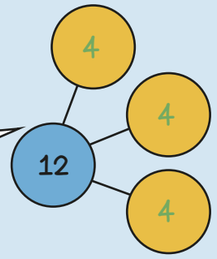

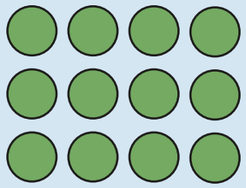

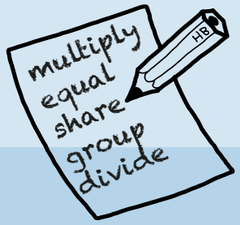

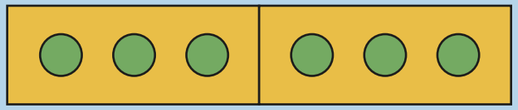

The groups are equal

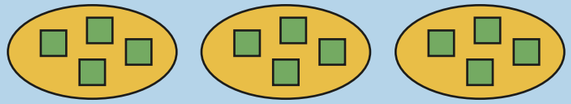

Half of 6 is 3
6 shared equally into
2 groups is
3 in each group

12 divided equally into
3 groups is
4 in each group

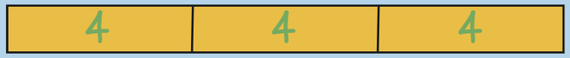

The groups are equal

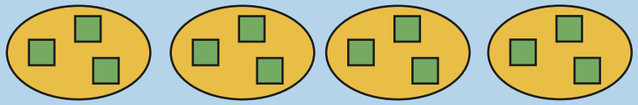

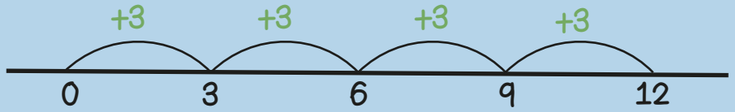

12 divided equally
into groups of 3
is 4 groups

There are four 3s
in twelve

Year 1 Term 6

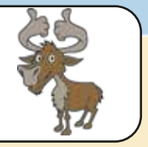

Bronze coins

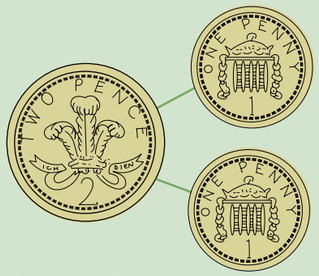

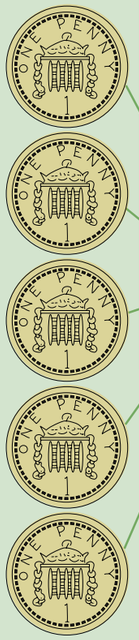

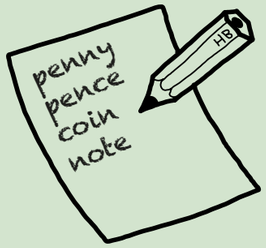

2p coin
1p coin

Silver coins

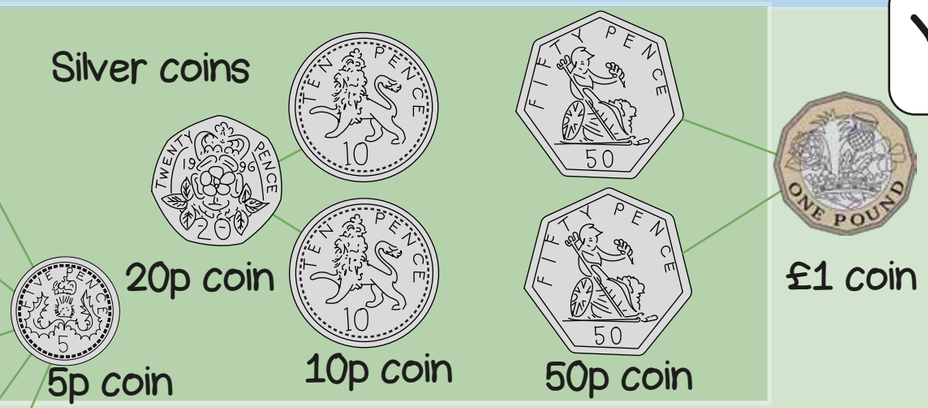

20p coin
10p coin
50p coin
5p coin
£1 coin

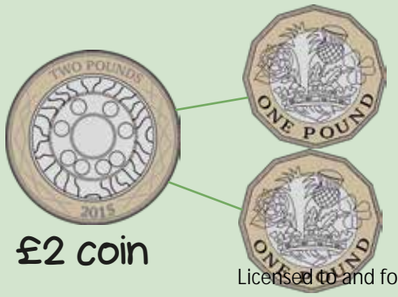

£2 coin

Notes

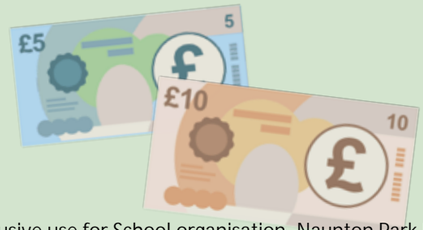

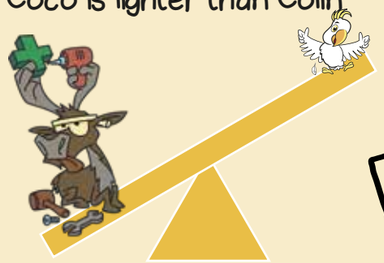

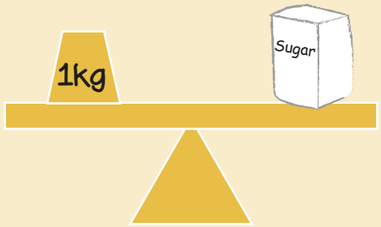

The Colin is heavier than Coco
so Coco is lighter than Colin

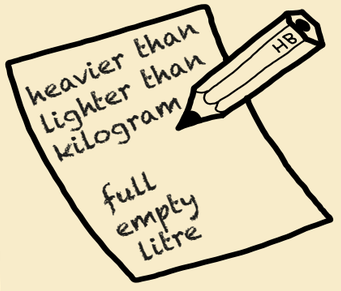

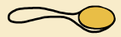

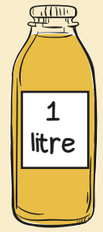

The spoon holds less than the bottle
The bottle holds more than the spoon

www.buzzardpublishing.com
Licensed to and for the exclusive use for School organisation_Naunton Park Primary School
www.candomathsclub.co.uk